STUDENT WORKSHEET

SYMMETRY SNOWFLAKES 1

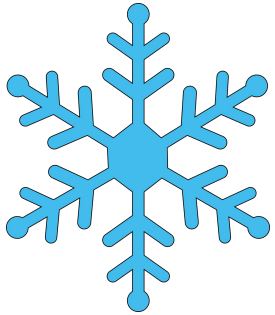

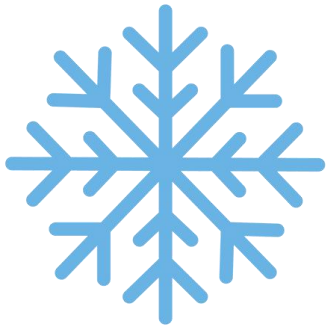

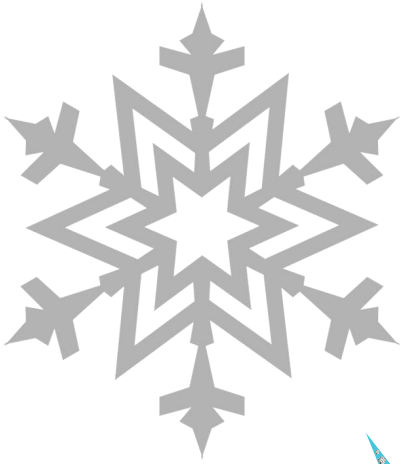

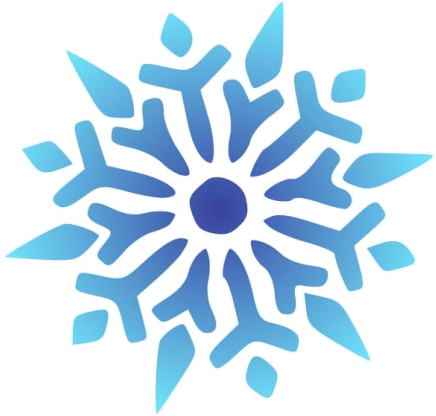

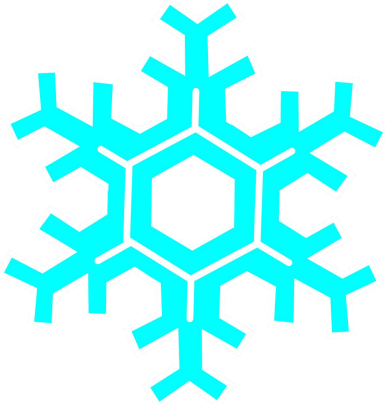

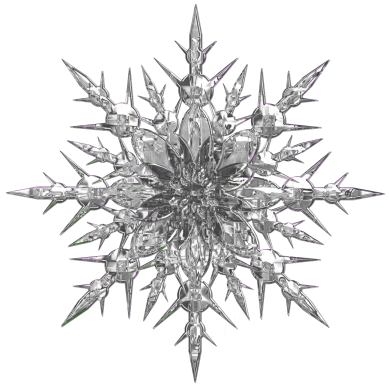

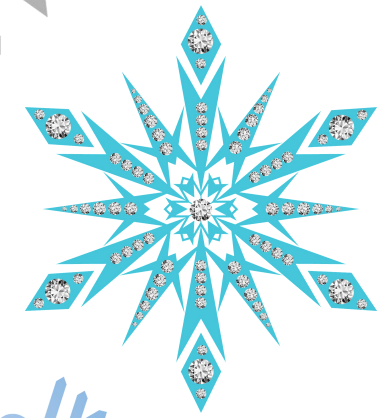

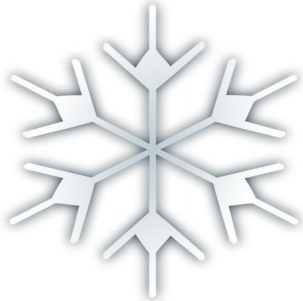

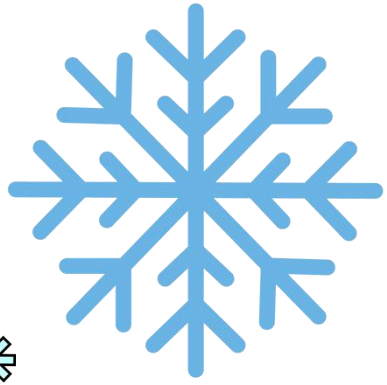

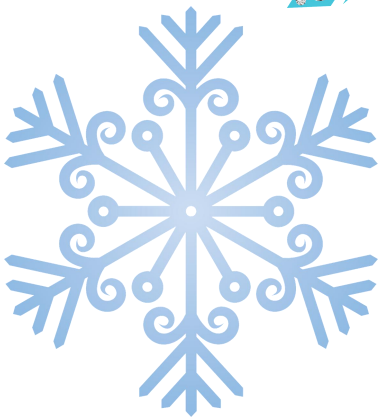

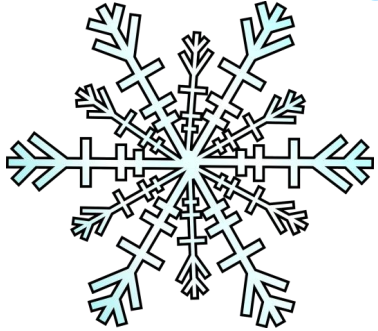

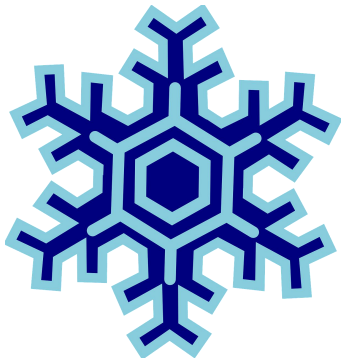

Can you find all the lines of symmetry on the snowflakes

STUDENT WORKSHEET

SYMMETRY SNOWFLAKES 2

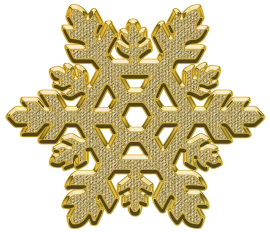

Can you find all the lines of symmetry on the snowflakes

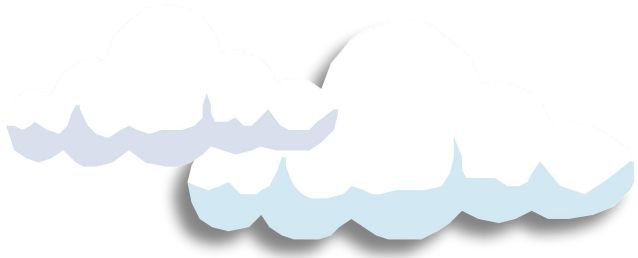

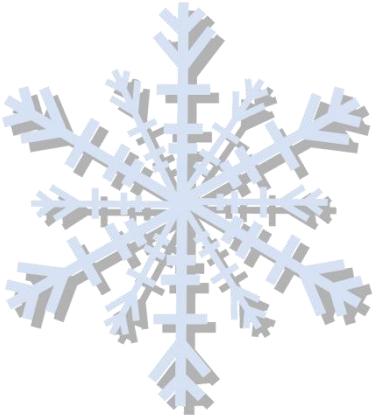

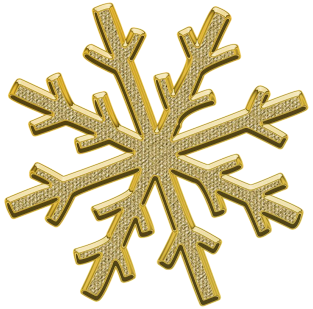

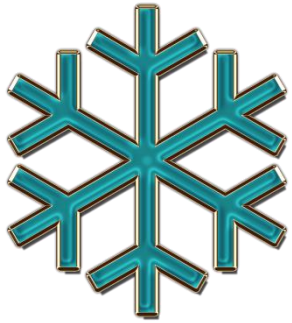

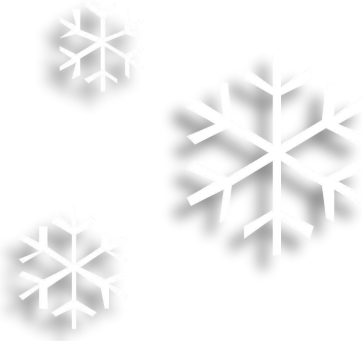

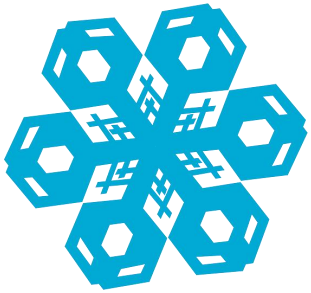

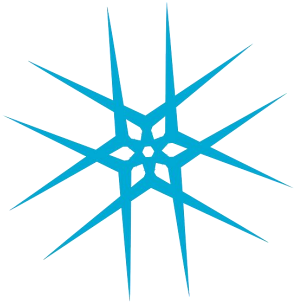

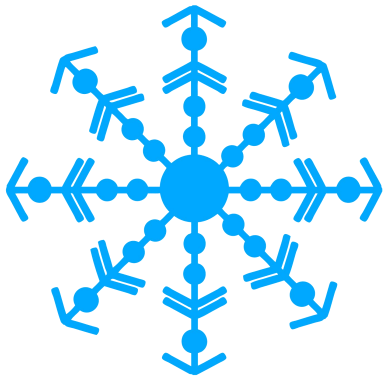

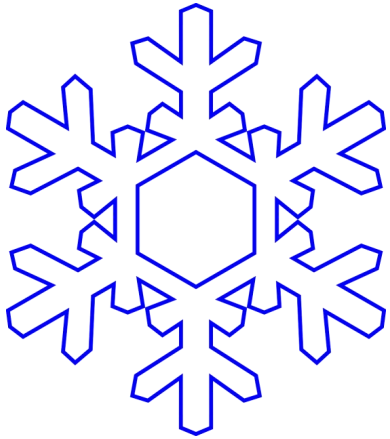

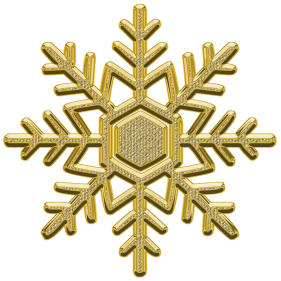

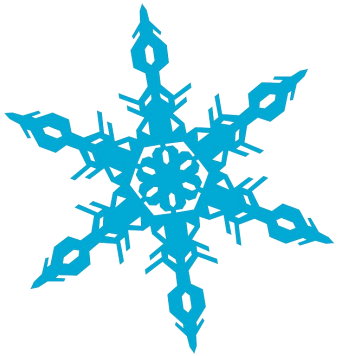

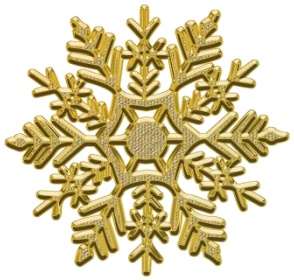

STUDENT WORKSHEET

SYMMETRY SNOWFLAKES 3

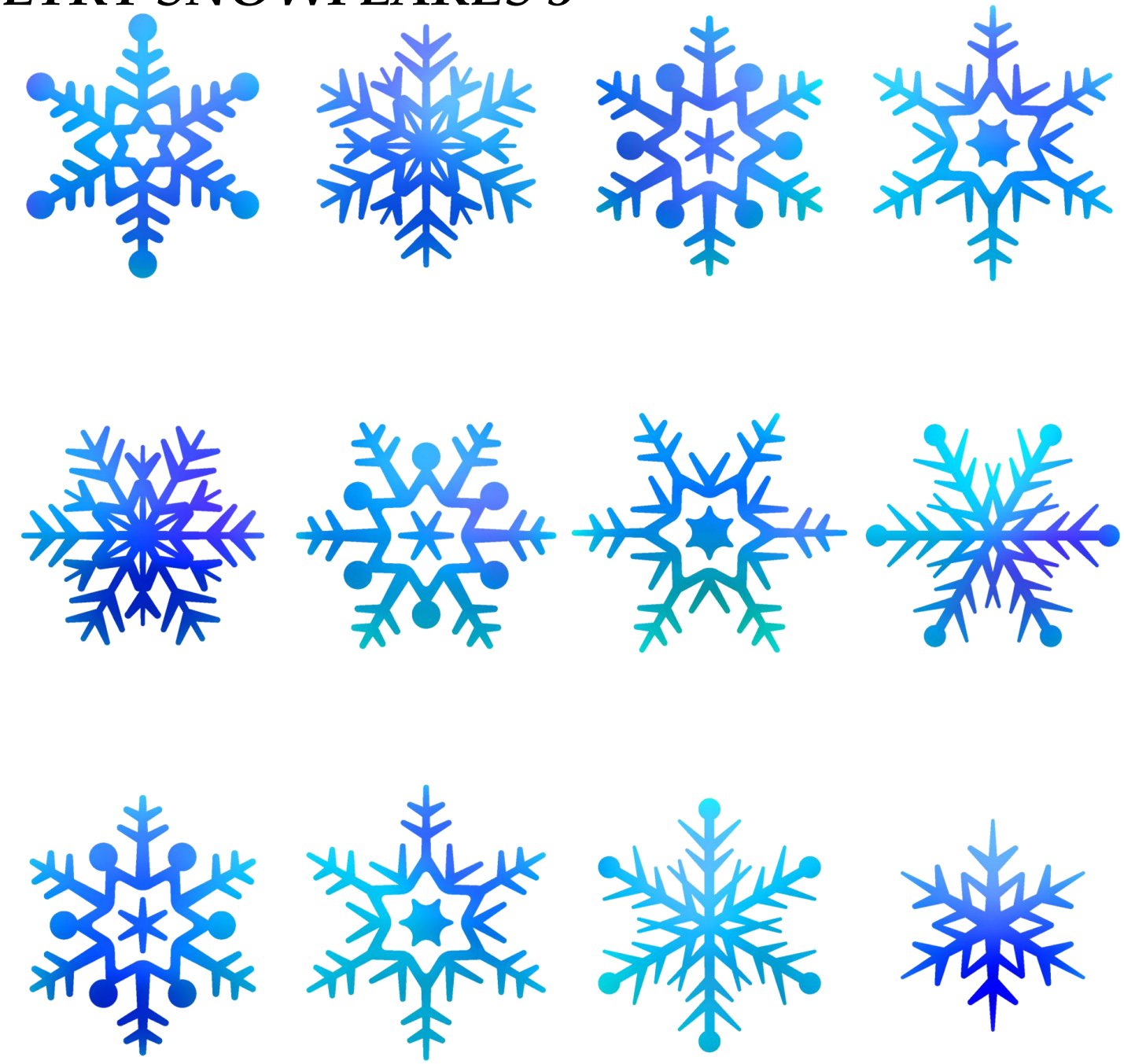

Can you find all the lines of symmetry on the snowflakes?